COUNT THE FAST FOOD RESTAURANTS

Make a bar graph by coloring in a square next to each fast food restaurant you see on the road. Which restaurant chain did you see most often? Which least often? Did you stop to eat at any?

Arby's								
BURGER KING								
Chick-fil-A								
Domino's Pizza								
Jack in the box								
KFC								
McDonald's								
STARBUCKS COFFEE								
SUBWAY								
TACO BELL								

© 2019 by Jennifer Flanders. For more free printables, please visit www.flandersfamily.info

COUNT THE FAST FOOD RESTAURANTS

Make a bar graph by coloring in a square next to each fast food restaurant you see on the road. Which restaurant chain did you see most often? Which least often? Did you stop to eat at any?

Arby's								
Burger King								
Chick-fil-A								
Domino's Pizza								
Jack in the box								
KFC								
McDonald's								
Starbucks Coffee								
Subway								
Taco Bell								

© 2019 by Jennifer Flanders. For more free printables, please visit www.flandersfamily.info